Путешествие на планету «Математика»

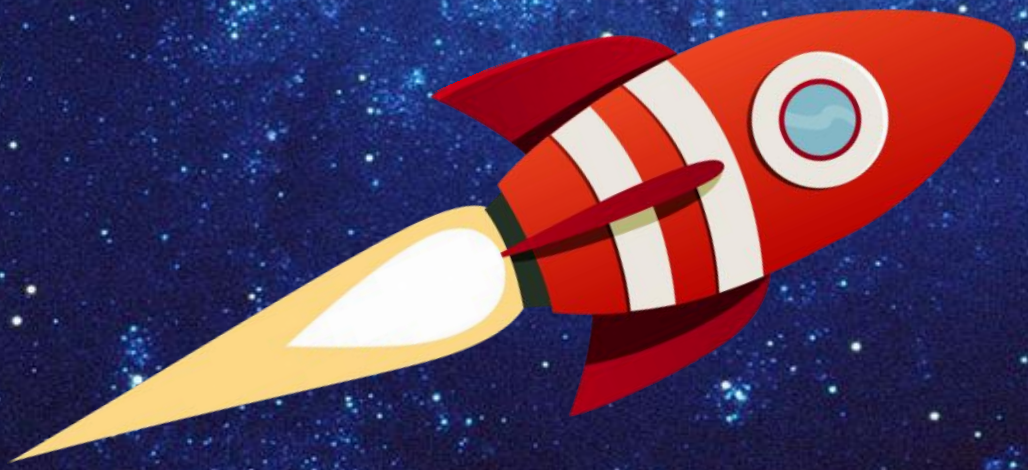

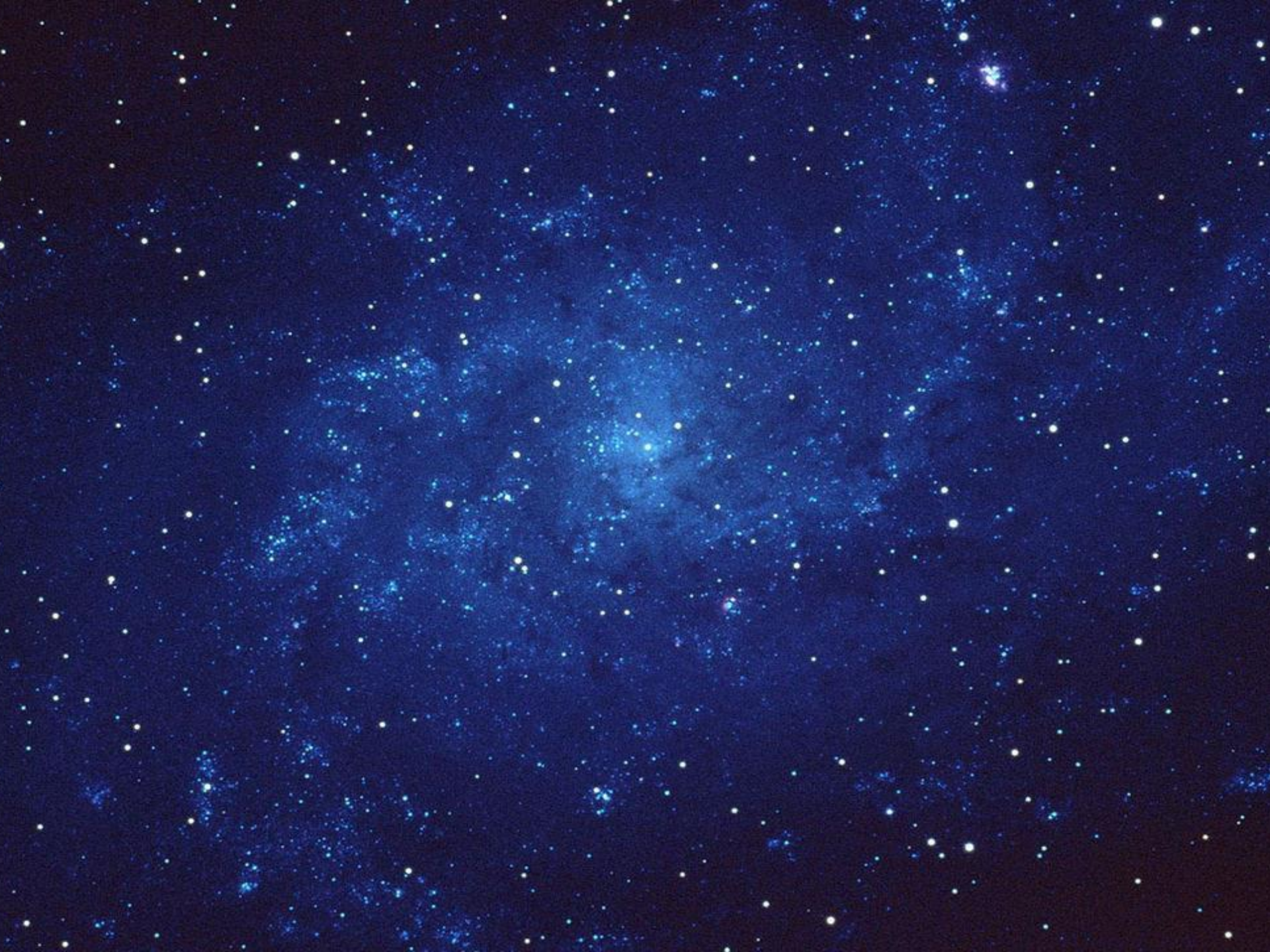

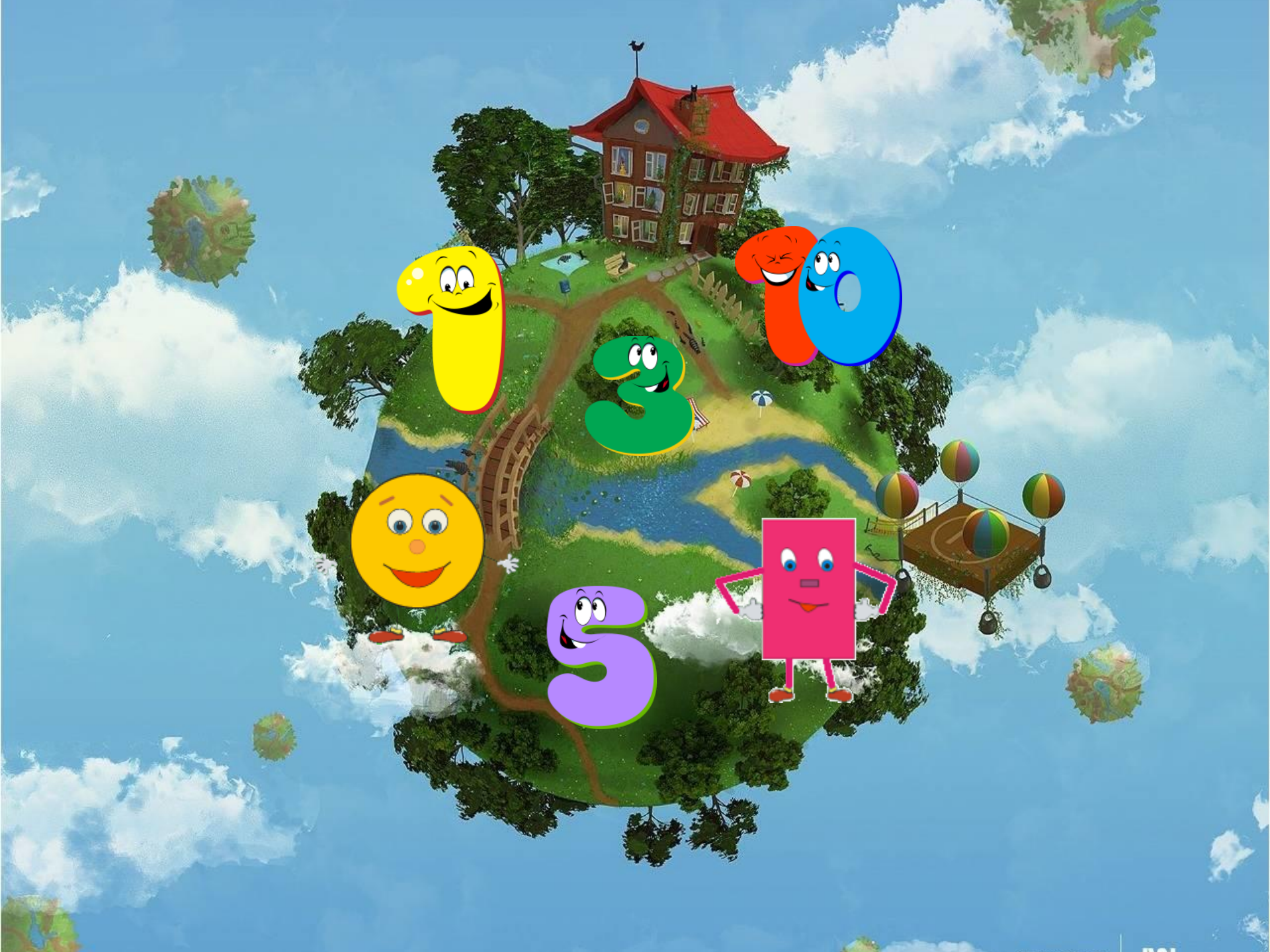

1

8

16

C

5

10

А

у

9

с

Ц

Я

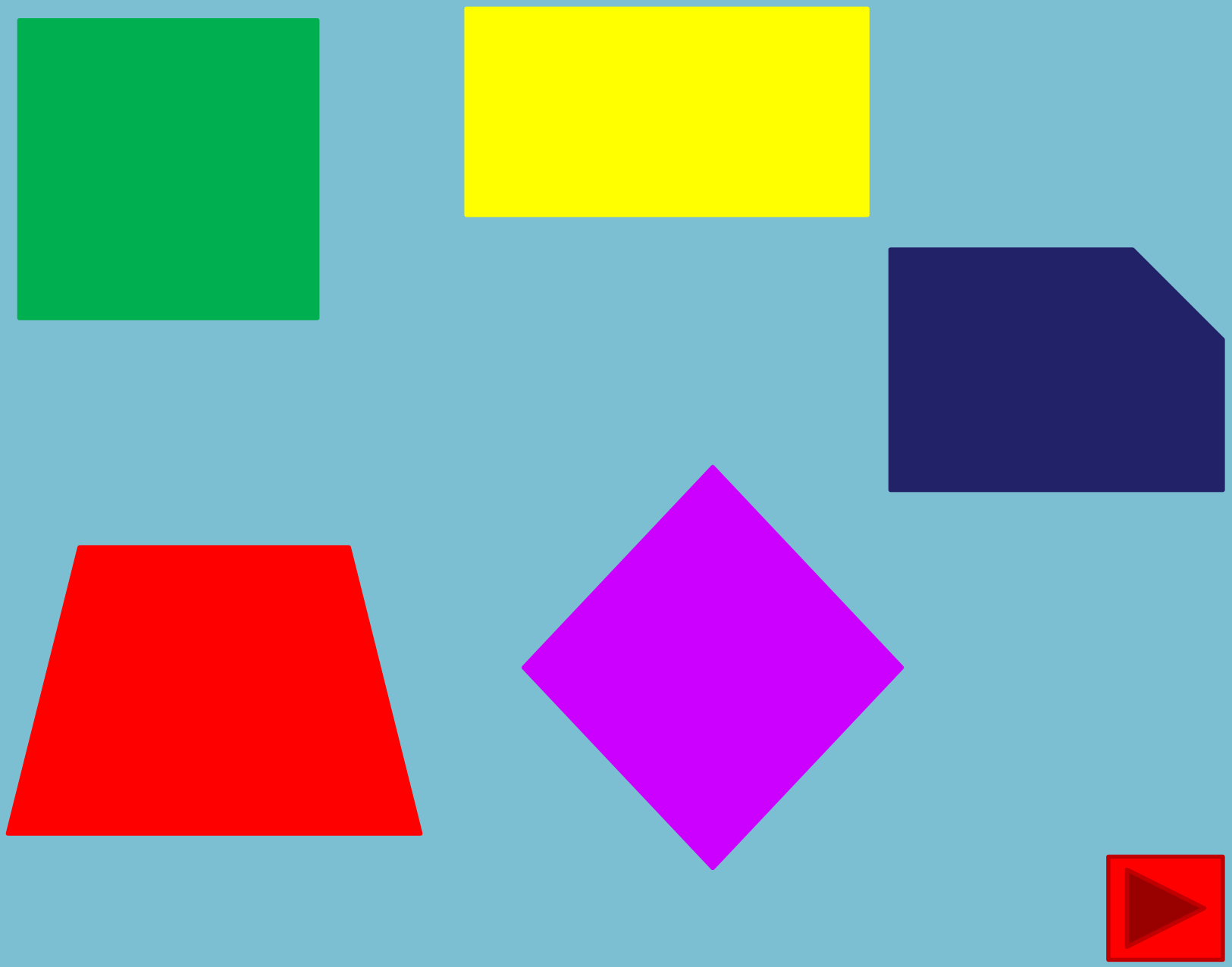

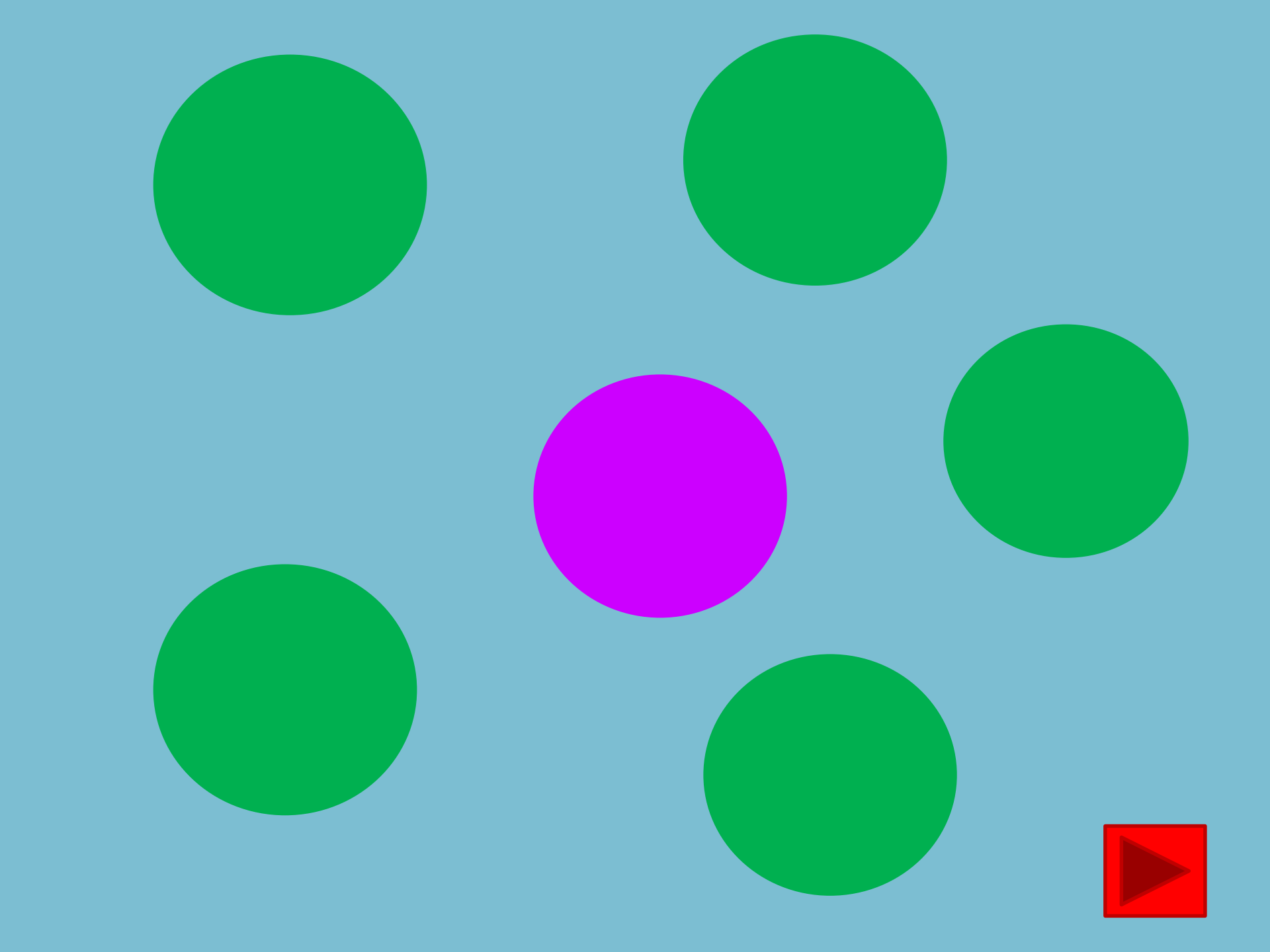

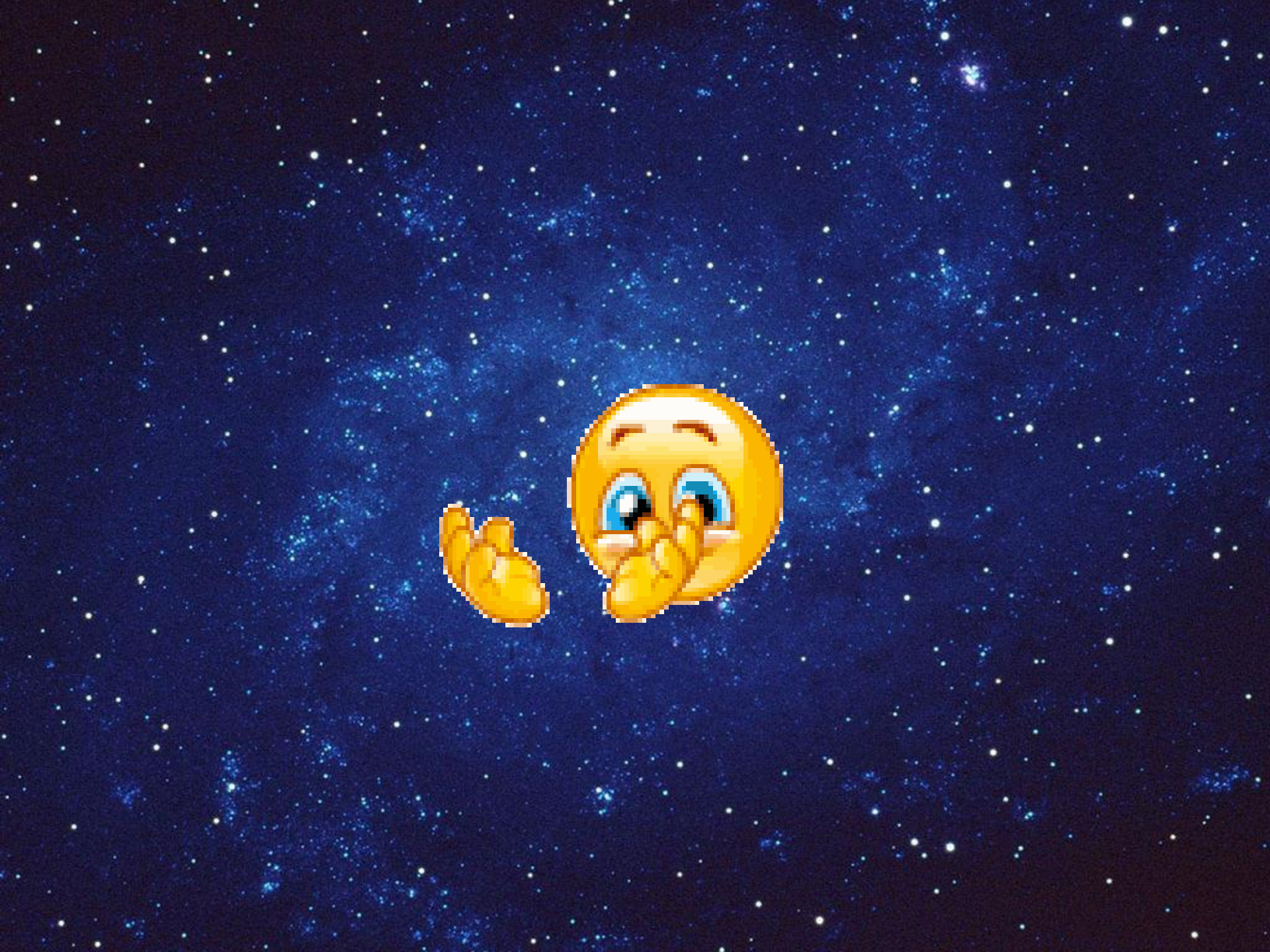

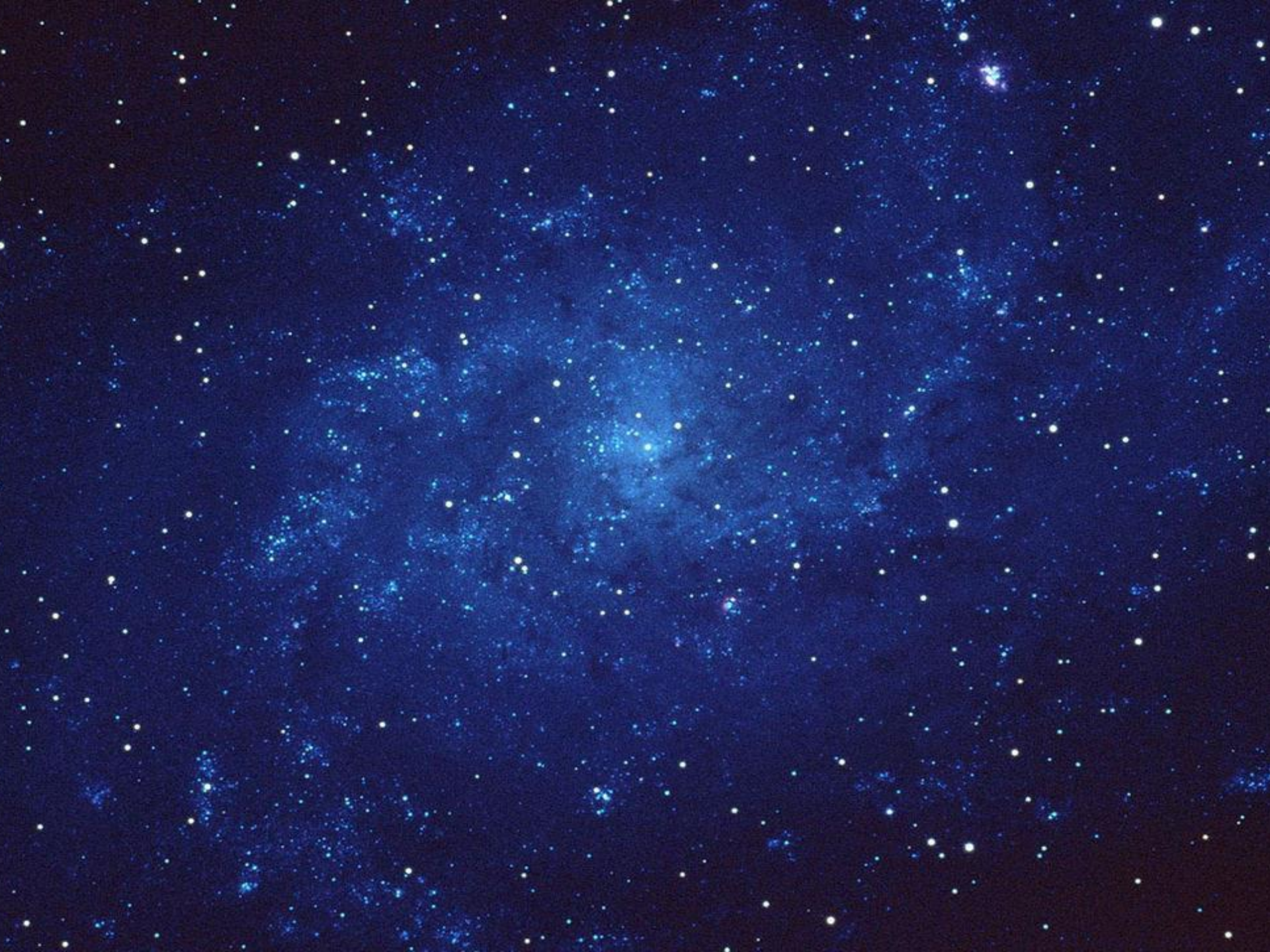

Найди и покажи
5 треугольников и 1 четырехугольник

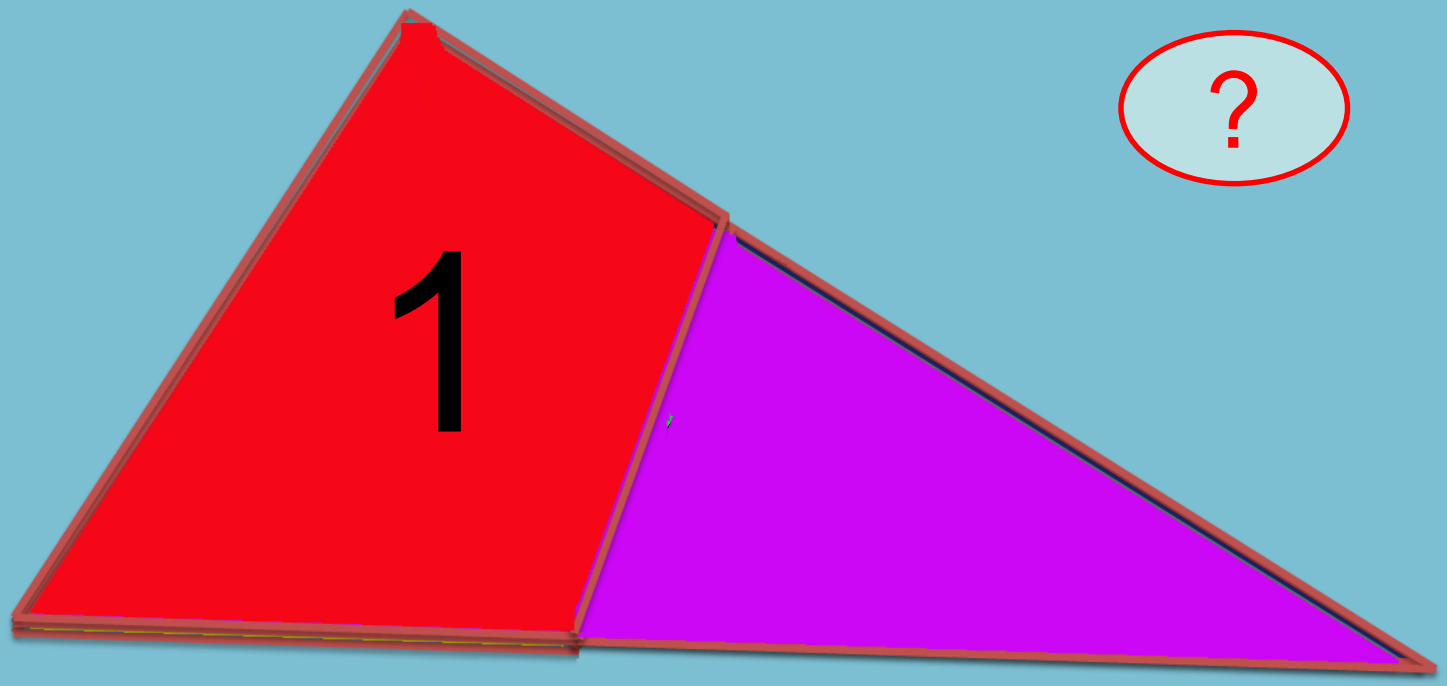

?

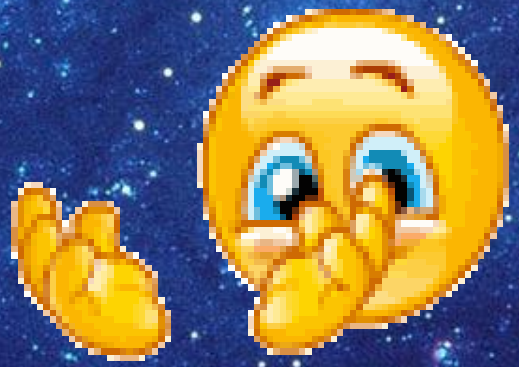

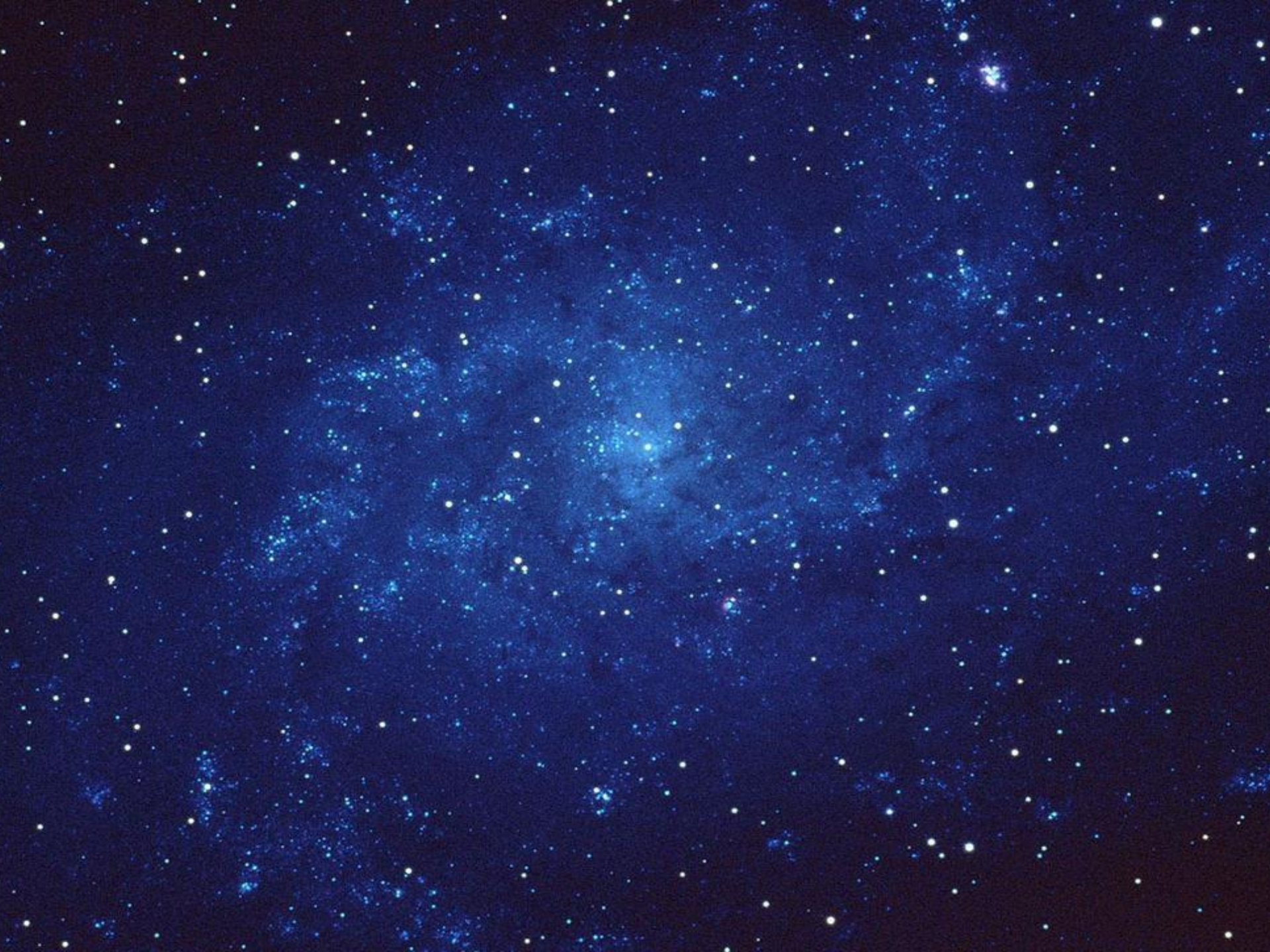

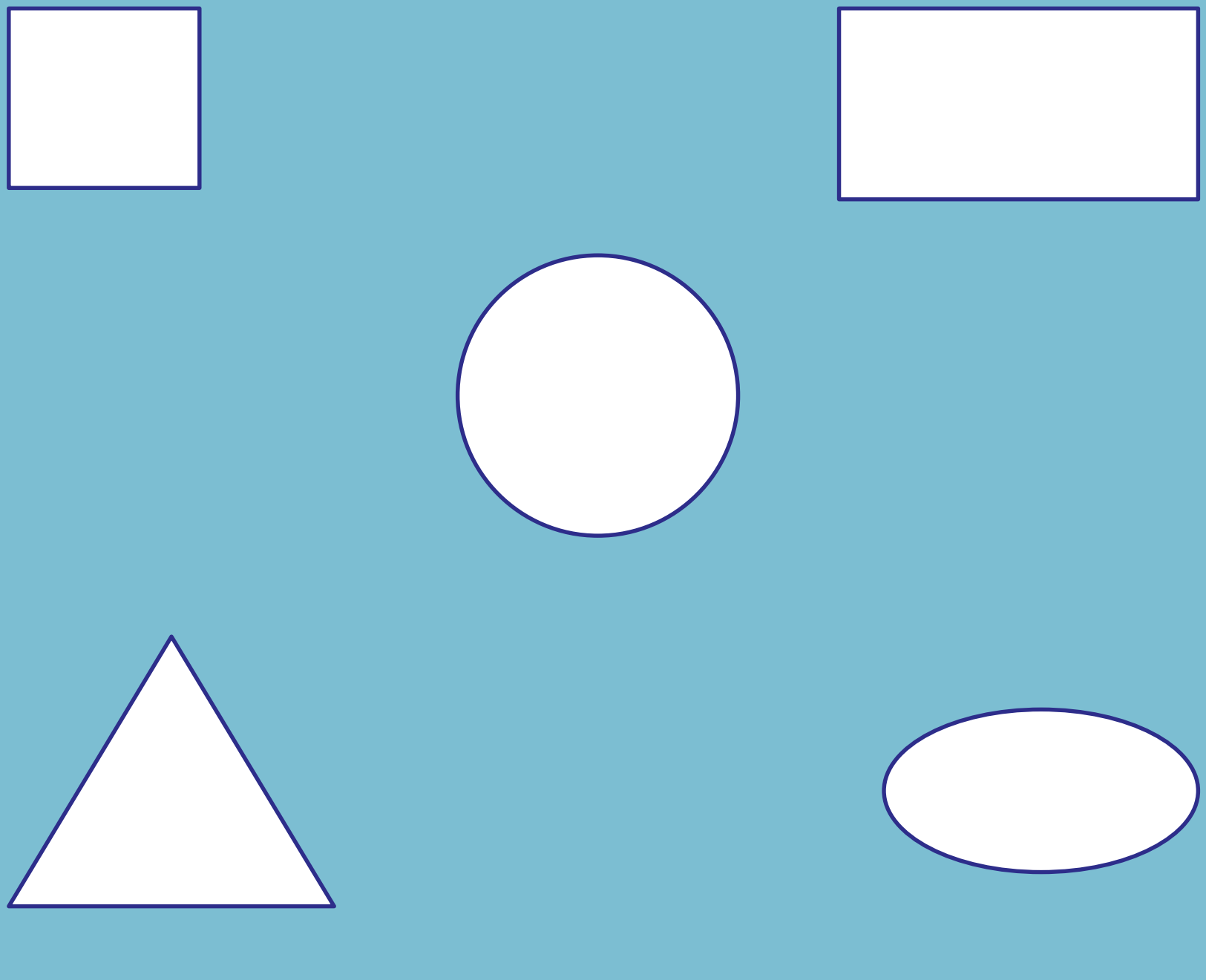

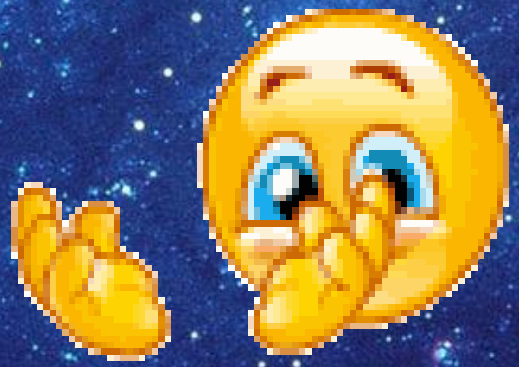

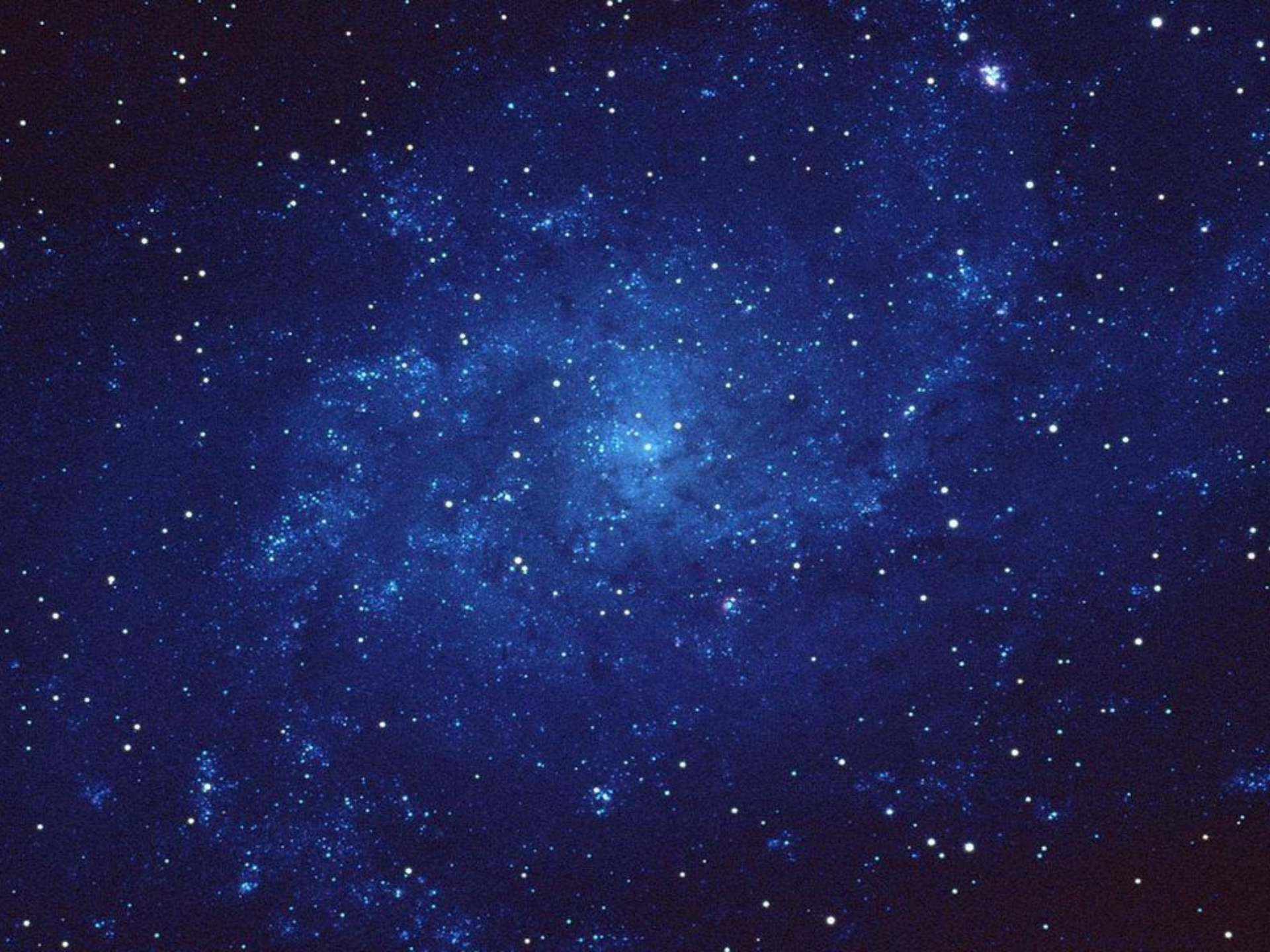

1 < 2 < 3

6 < 7 < 8

5 < 6 < 7

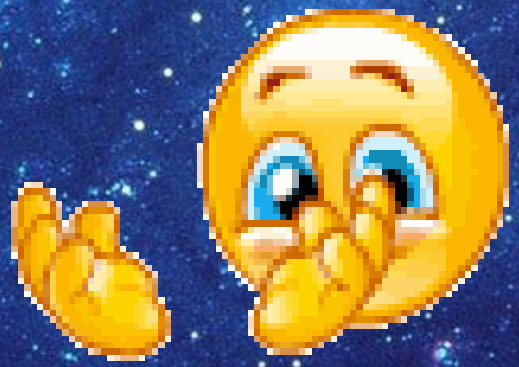

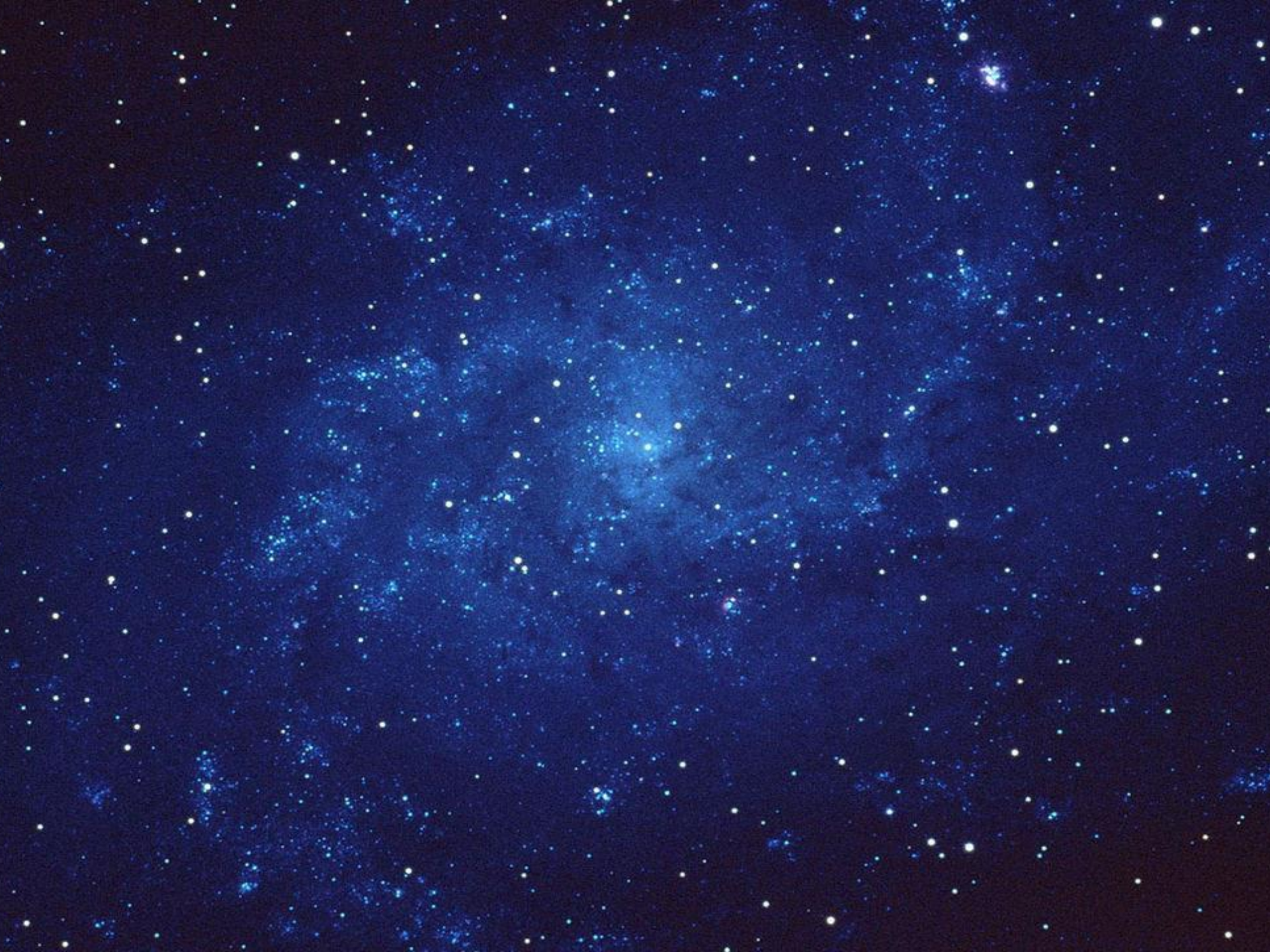

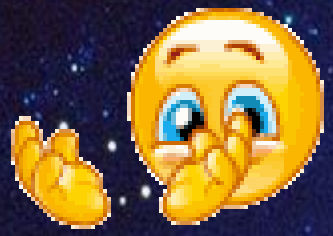

1 9 3 2 8 6

5 4 7 10

Молодцы!

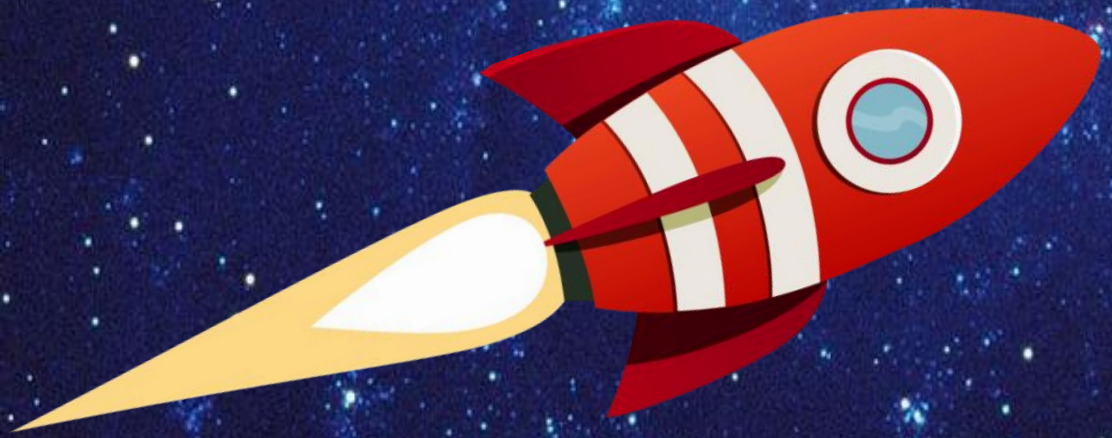

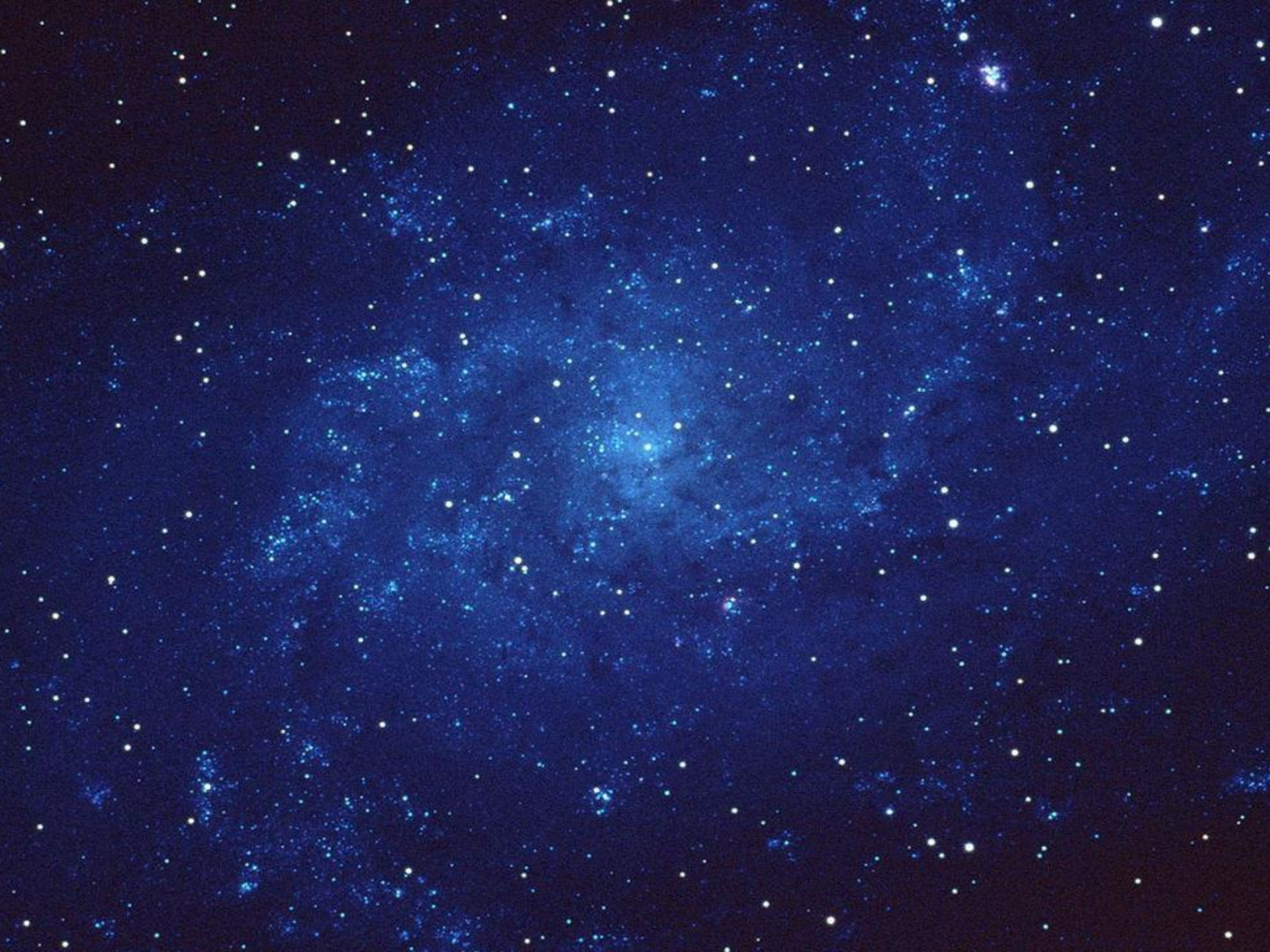